Ladybird Doubles

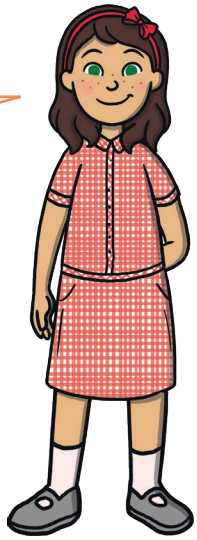

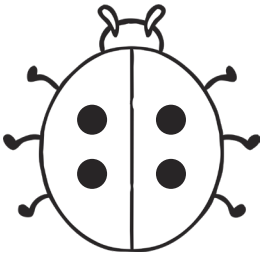

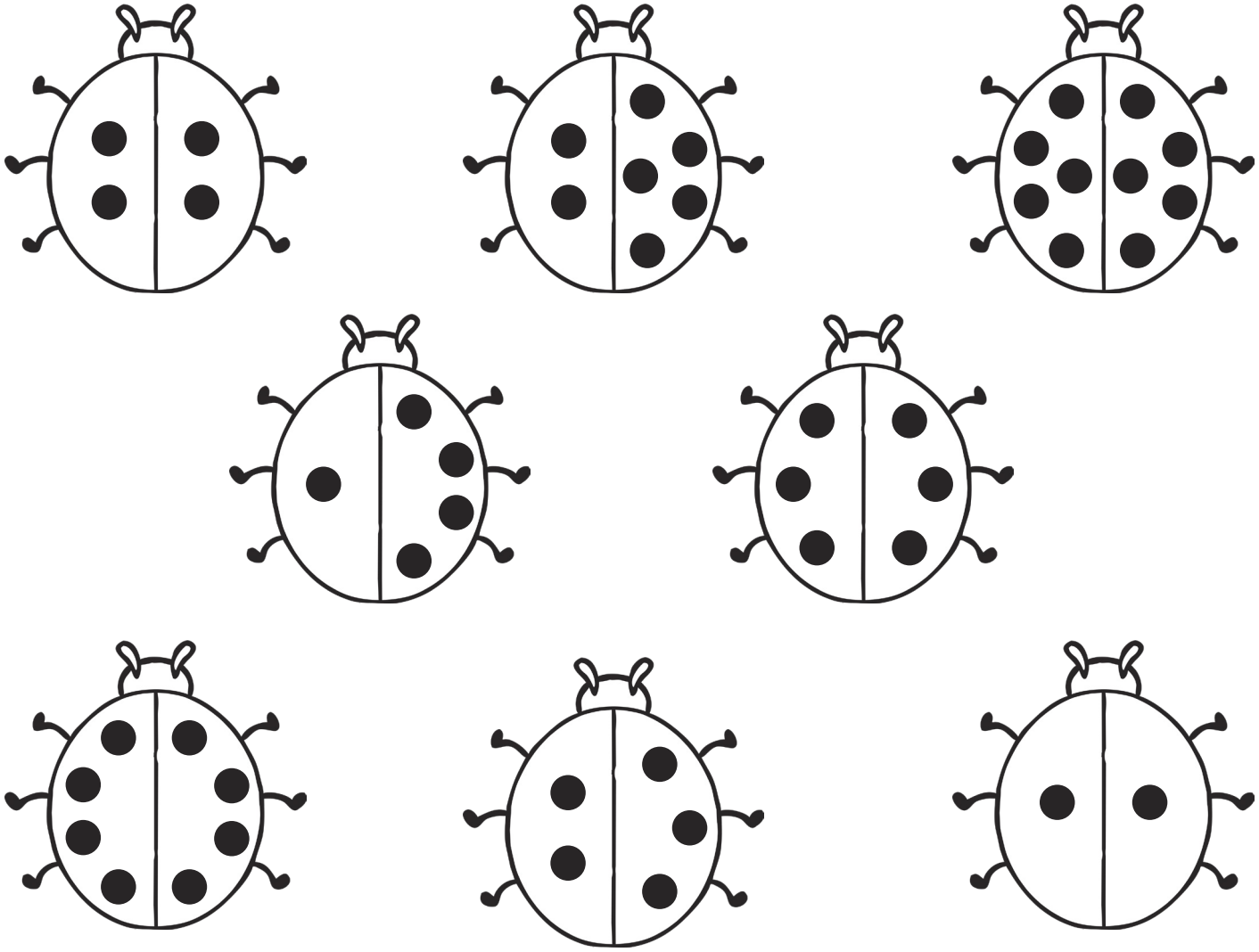

Look carefully at these ladybirds. Some of them are special doubles ladybirds – they have the same number of spots on each side of their back. Can you colour all of the doubles ladybirds?

I found a doubles ladybird!
It has 2 spots on each side.
Double 2 is 4.

visit twinkl.com

Ladybird Doubles

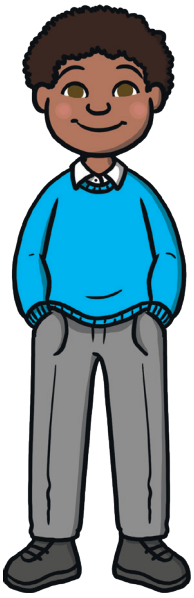

Now, try drawing your own doubles ladybirds. Draw the same number of spots onto each side of a ladybird and then write the double that you find.

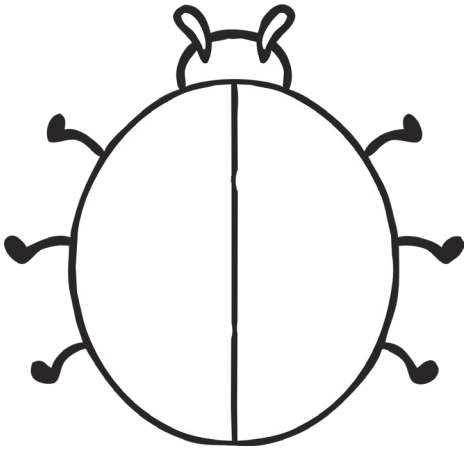

double ☐ is ☐

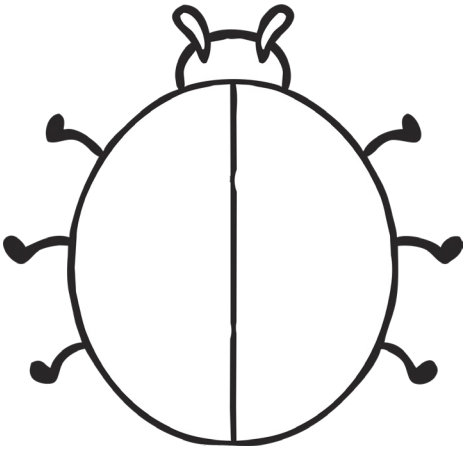

double ☐ is ☐

visit twinkl.com